PRE-MATH STIMULATION

ibuerte

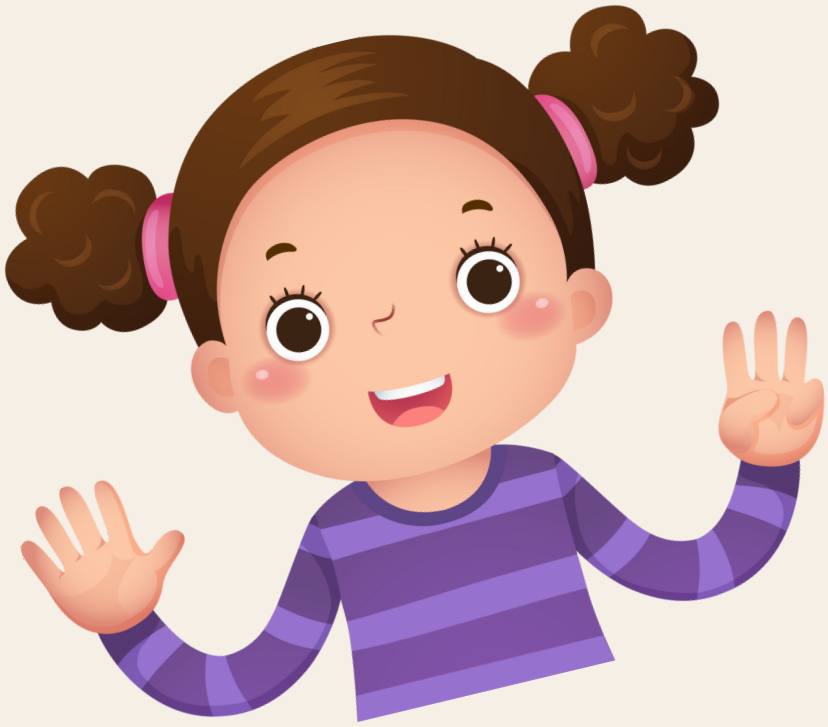

ibuerte

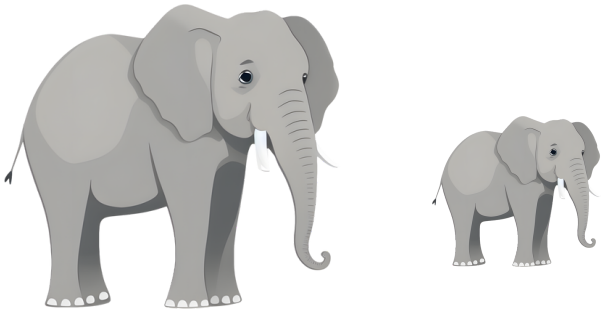

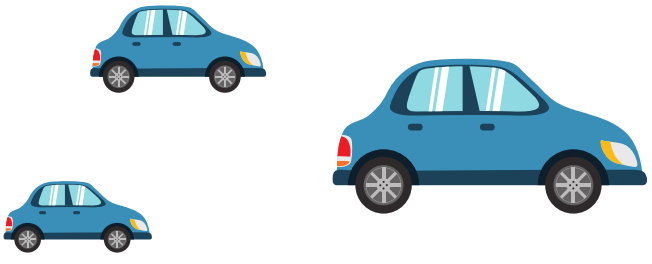

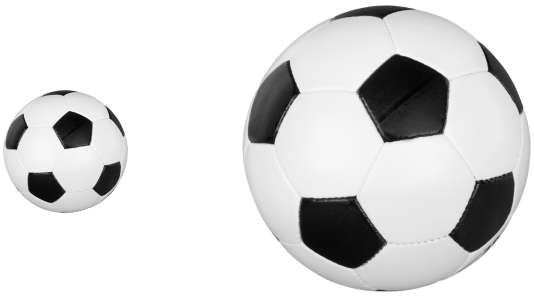

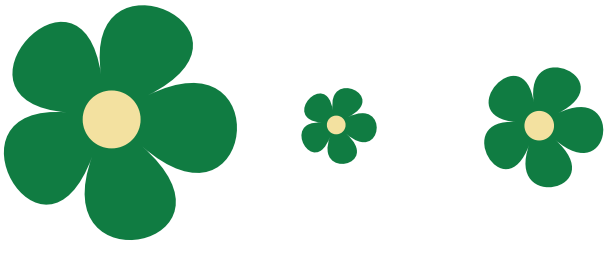

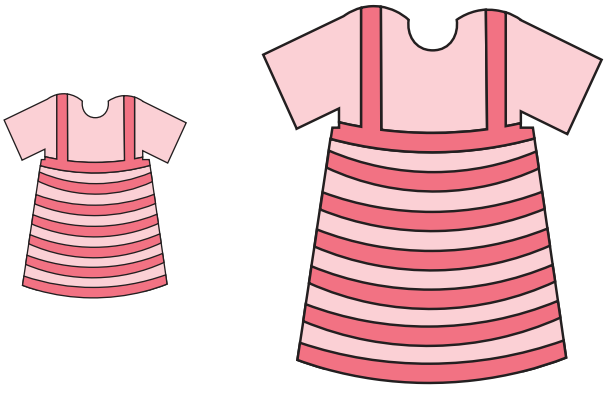

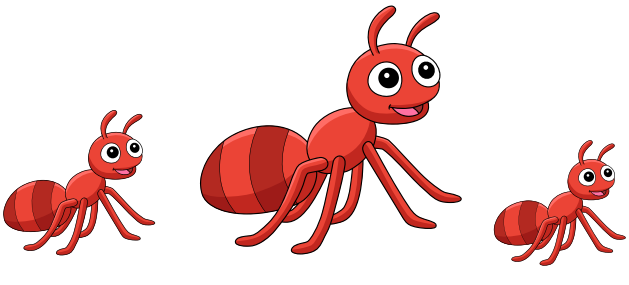

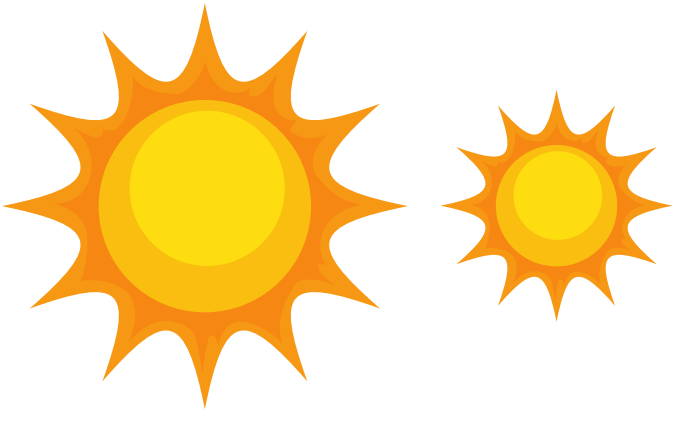

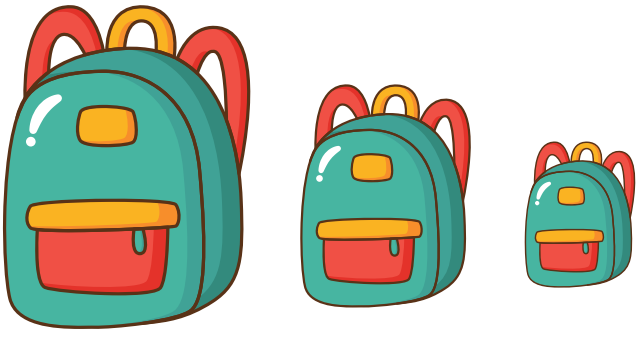

Circle the picture that is bigger!

ibuerte

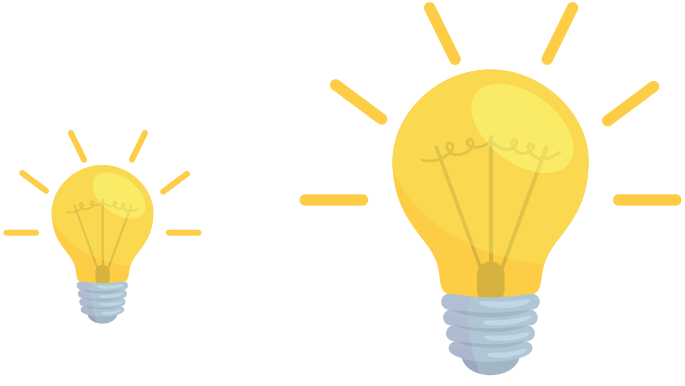

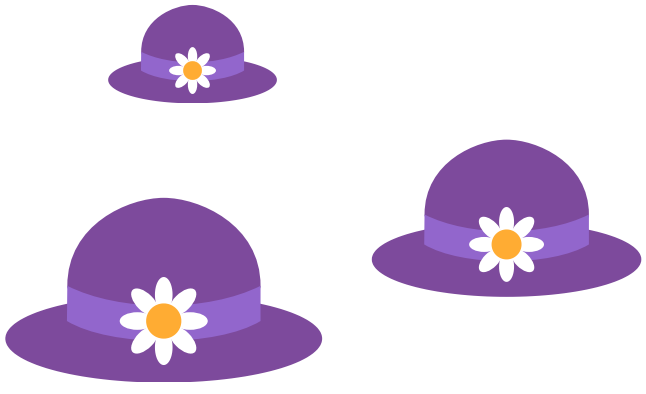

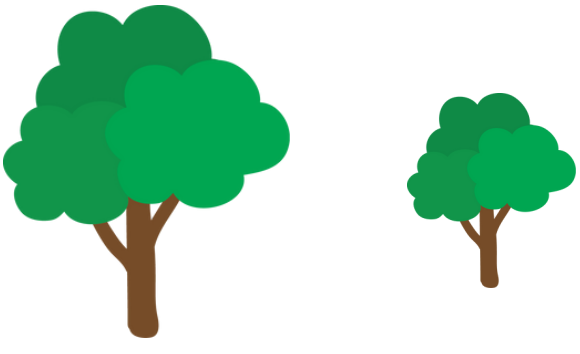

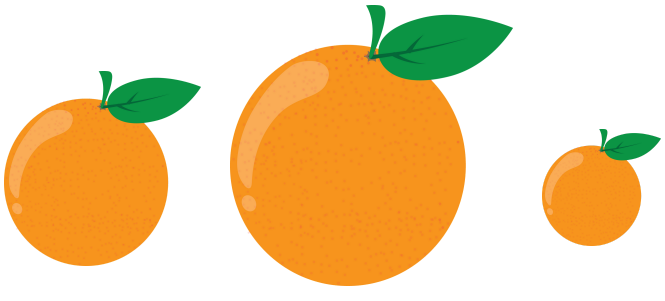

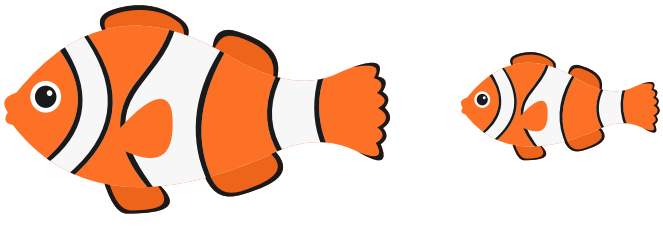

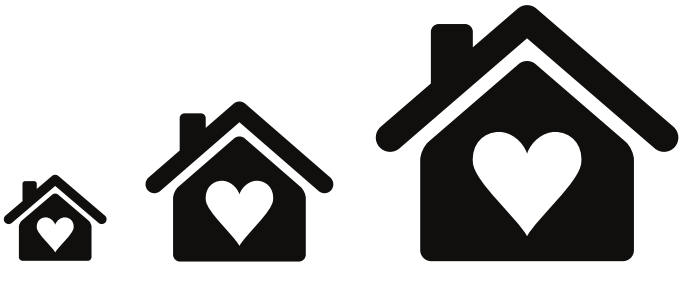

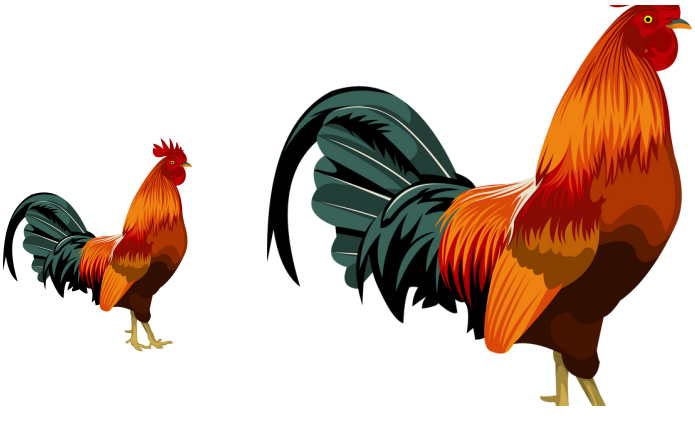

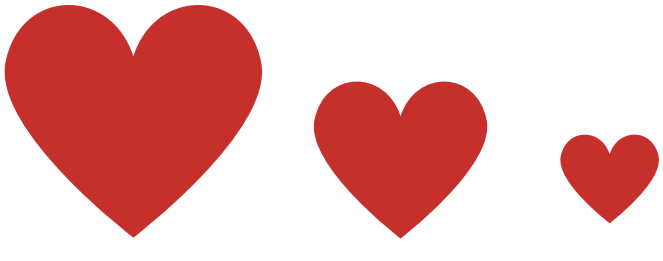

Circle the picture that is smaller!

ibuerte

Circle the picture that is longer!

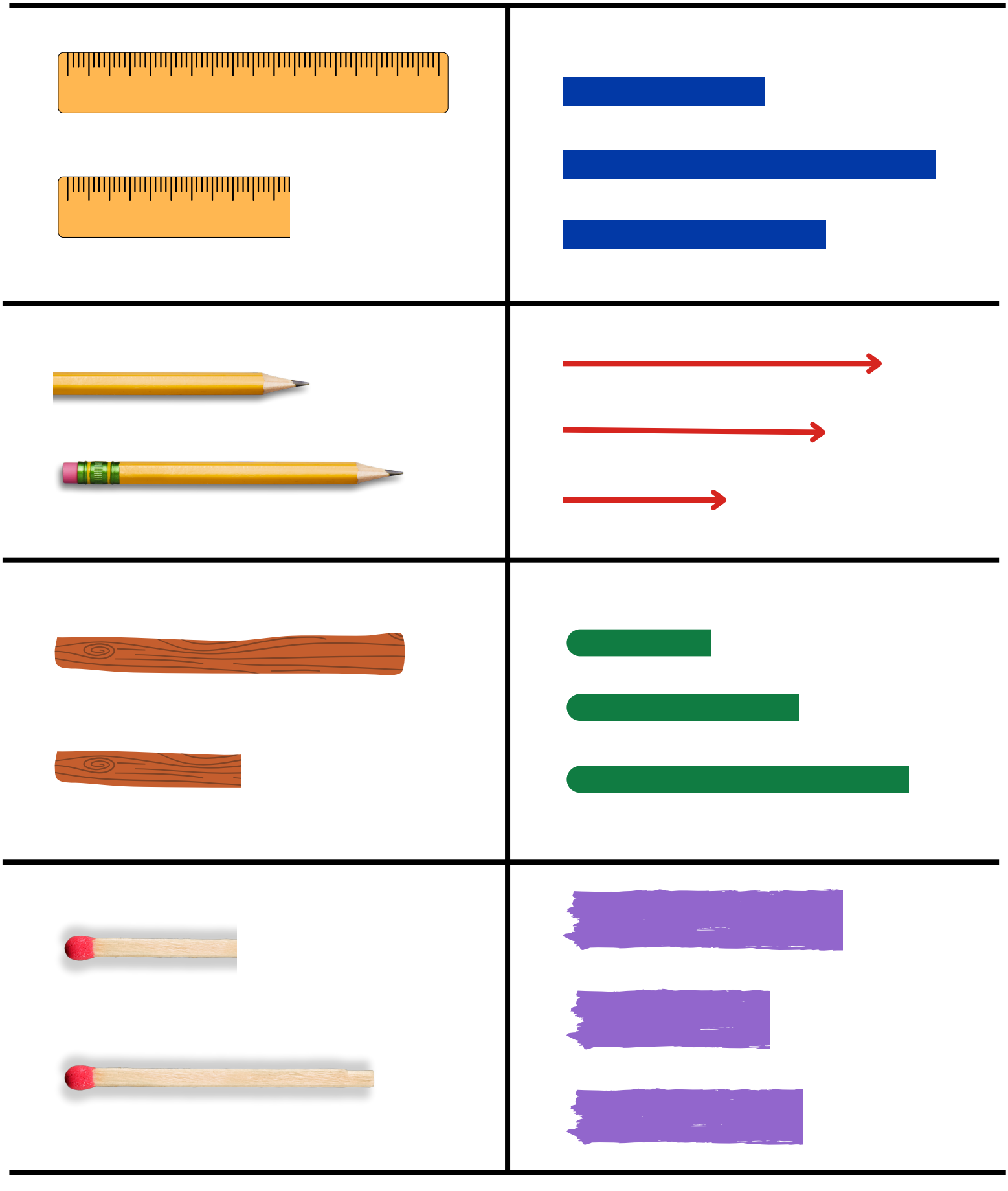

ibuerte

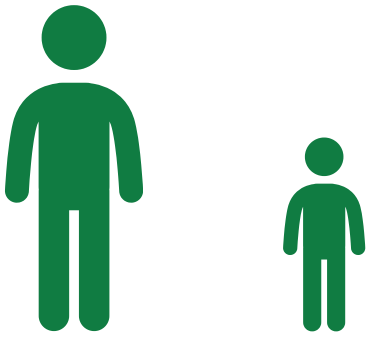

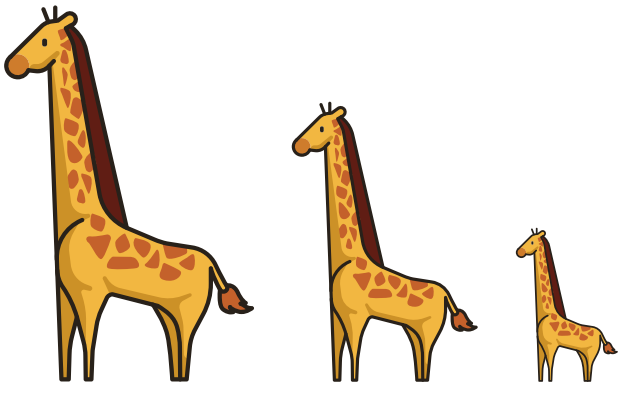

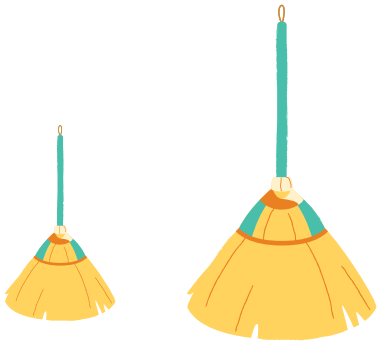

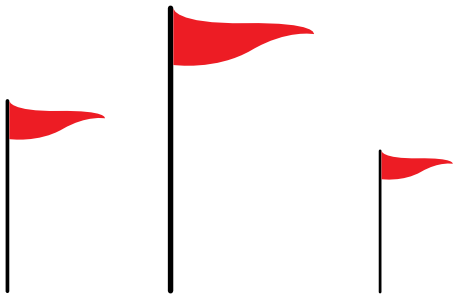

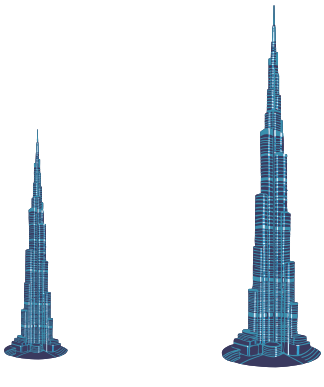

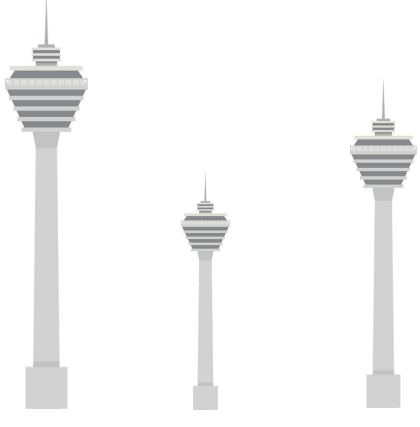

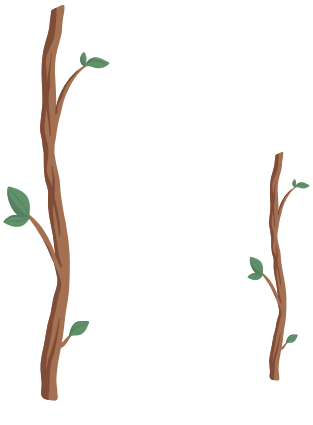

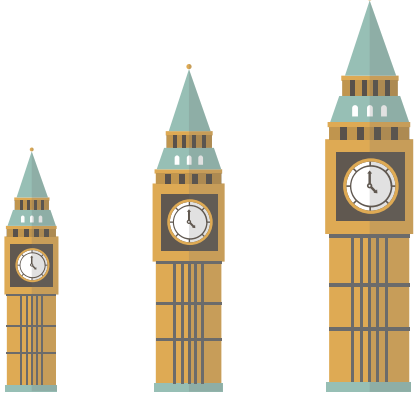

Circle the picture that is taller!

ibuerte

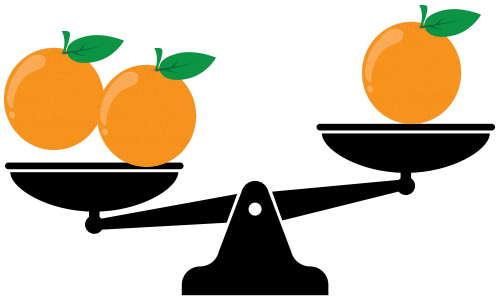

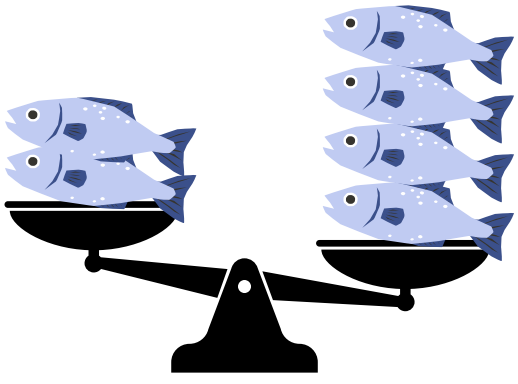

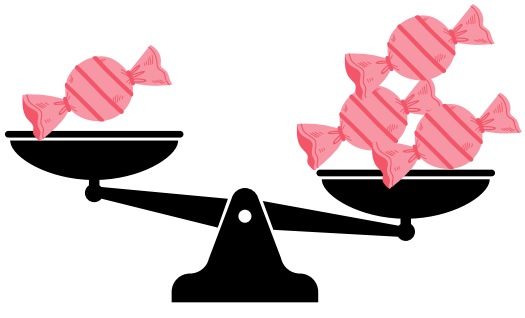

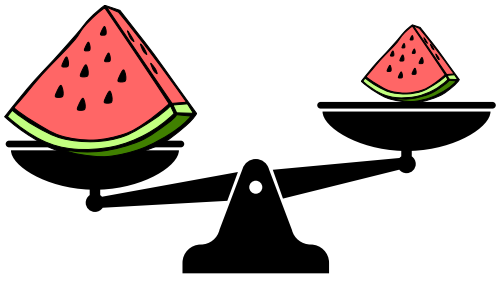

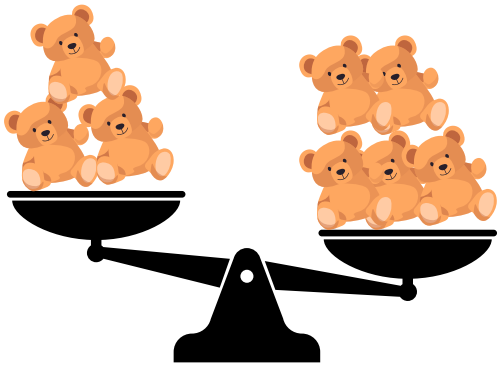

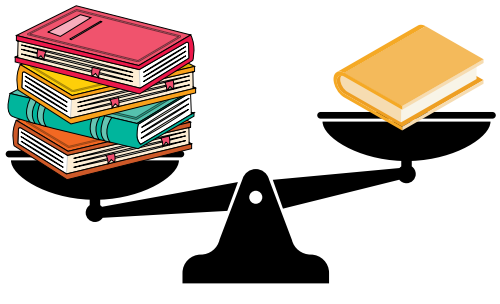

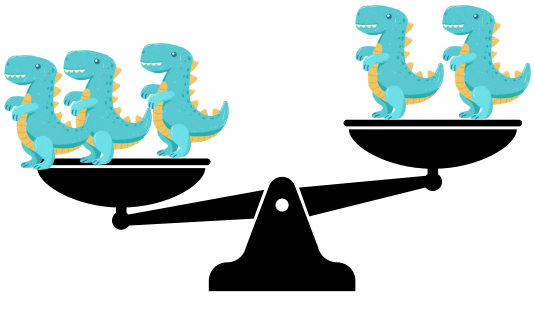

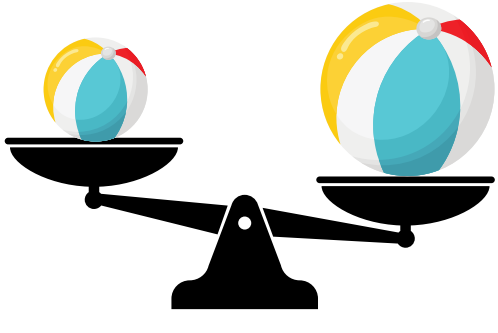

Circle the picture that is heavier!

ibuerte

Color the circles to match the number!

5 ○○○○○○○○○○

7 ○○○○○○○○○○

3 ○○○○○○○○○○

9 ○○○○○○○○○○

2 ○○○○○○○○○○

ibuerte

Color the circles to match the number!

10

11

13

15

ibuerte

Count and circle the correct number!

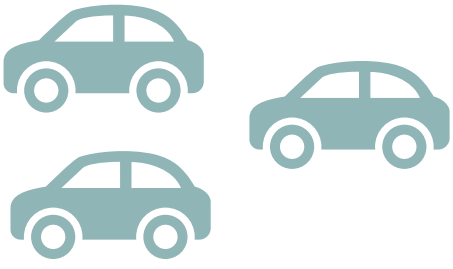

1 2 3 4 5

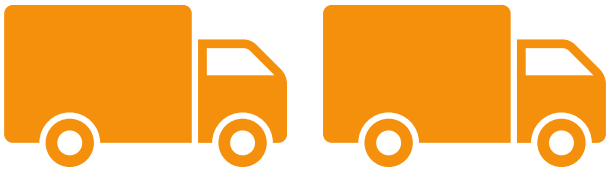

1 2 3 4 5

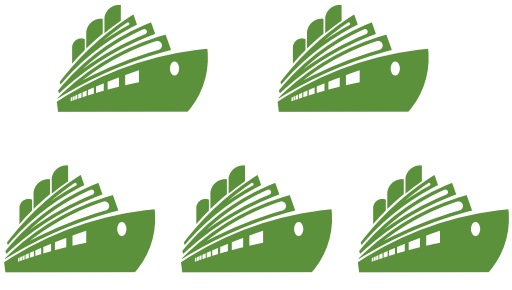

1 2 3 4 5

6 7 8 9 1 0

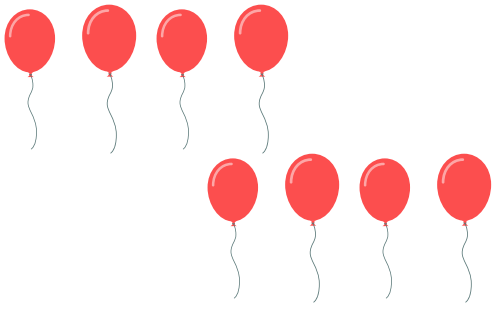

6 7 8 9 1 0

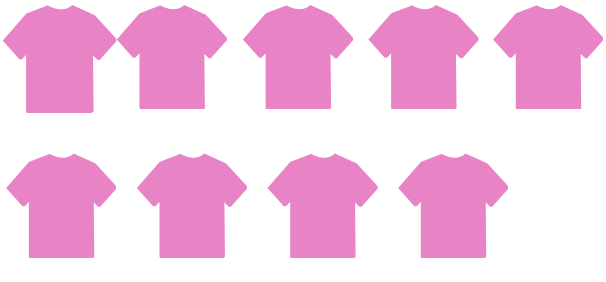

6 7 8 9 1 0

ibuerte

Count and circle the correct number!

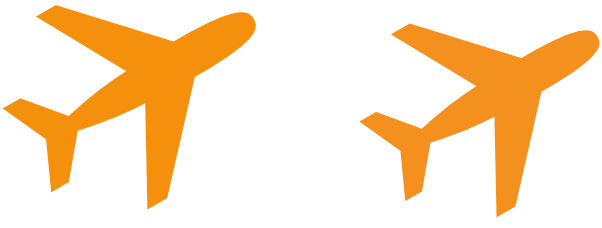

1 2 3 4 5

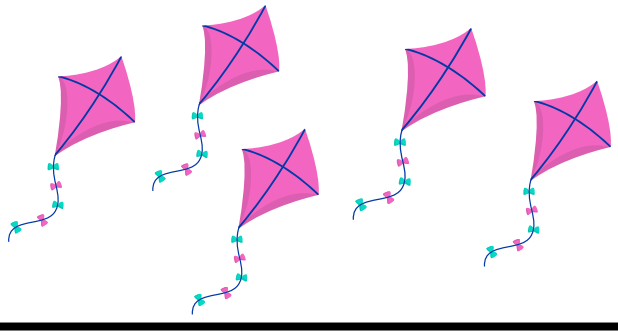

1 2 3 4 5

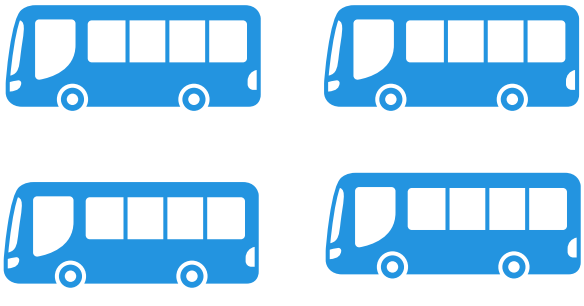

1 2 3 4 5

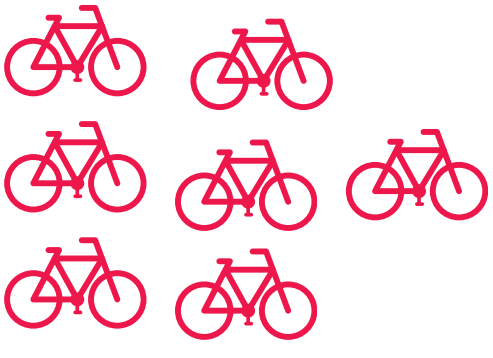

6 7 8 9 1 0

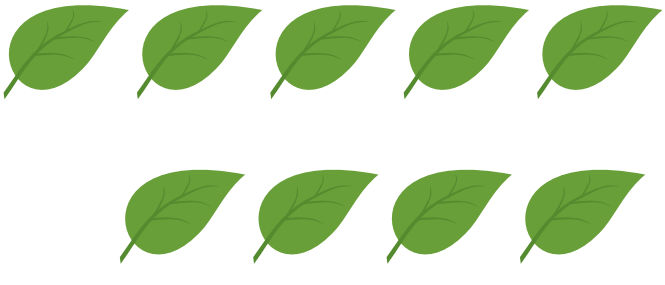

6 7 8 9 1 0

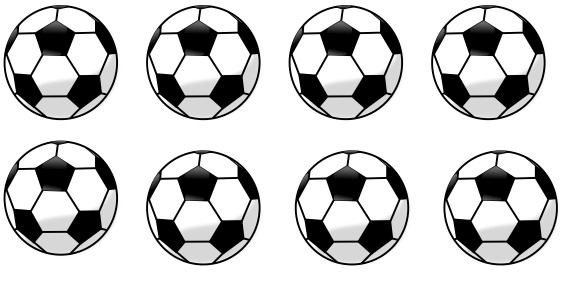

6 7 8 9 1 0

ibuerte

Write the missing number!

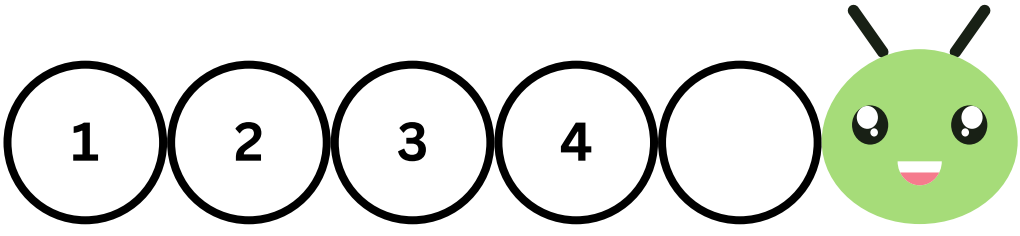

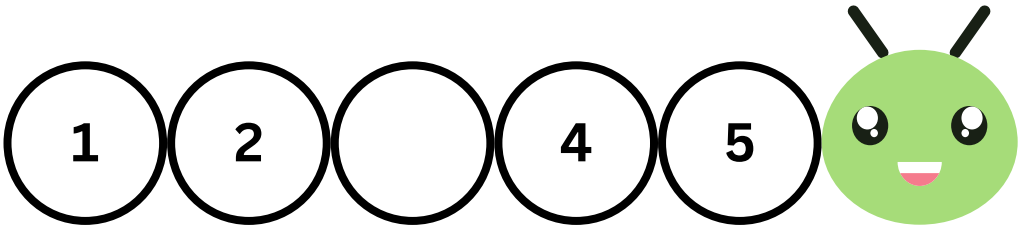

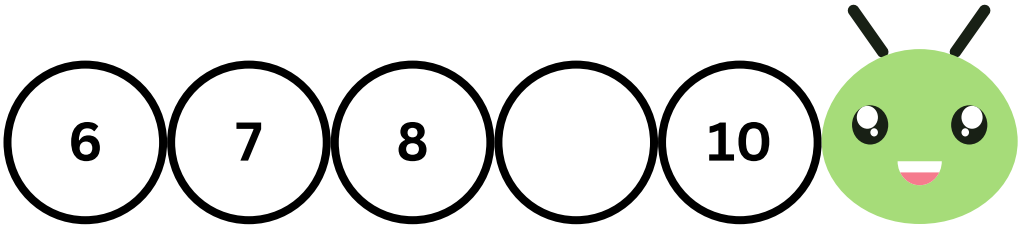

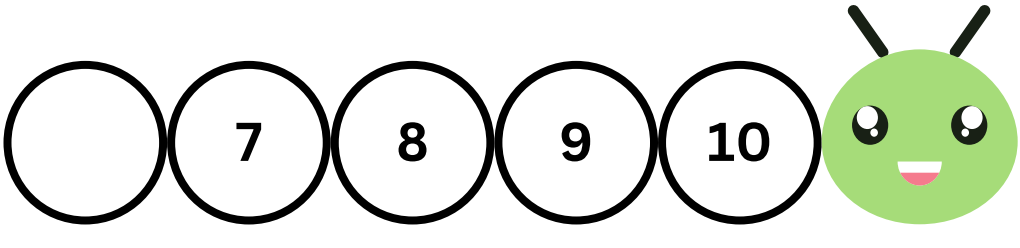

ibuerte

Put the correct sign in the box!
(> greater than, < less than, = equal to)

4	☐	8	7	☐	13
5	☐	2	12	☐	5
4	☐	3	6	☐	13
7	☐	8	14	☐	13
9	☐	9	11	☐	16
11	☐	7	7	☐	20

ibuerte

Put the correct sign in the box!
(> greater than, < less than, = equal to)

3 ☐ 9

12 ☐ 6

25 ☐ 30

33 ☐ 45

78 ☐ 41

60 ☐ 120

56 ☐ 56

73 ☐ 68

26 ☐ 18

86 ☐ 54

103 ☐ 97

44 ☐ 60